TECHNICAL UNIVERSITY OF MOMBASA

FACULTY OF ENGINEERING AND TECHNOLOGY

DEPARTMENT OF BUILDING & CIVIL ENGINEERING

UNIVERSITY EXAMINATION FOR:

CERTIFICATE IN BUILDING

EBC1202 : CERTIFICATE IN QUANTITY SURVEYING 1I

END OF SEMESTER EXAMINATION

SERIES: AUGUST 2019

TIME: 2 HOURS

DATE: 2 AUGUST 2019

Instructions to Candidates

You should have the following for this examination

-Answer Booklet,

-examination pass

-student ID

- Scientific Calculator

This paper consists of five questions.

Attempt any THREE questions.

Do not write on the question paper.

QUESTION ONE (20 Marks)

Briefly explain the following parts of the bill of quanties

(i) Title and signature

(ii) Preliminaries

(iii) Preambles (specifications)

(iv) Measured works

(v) Prime cost and provisional sums

QUESTION TWO (20 Marks)

Take off quantities for a man –hole shown in figure **No.1**

Man-hole schedule

Internal Size	Cover level	Invert level	Invert depth	Step irons
1200x750	100.00	98.90	1.10	4

QUESTION THREE (20 Marks)

Take off quantities for the internal door shown in figure **No.2**

QUESTION FOUR (20 Marks)

Take off quantities for walling above D.P.C in figure **No.3**

QUESTION FIVE (20 Marks)

Take of quantities for the measurement of site clearance work shown in

figure **No. 4** using CESMM

Manholes

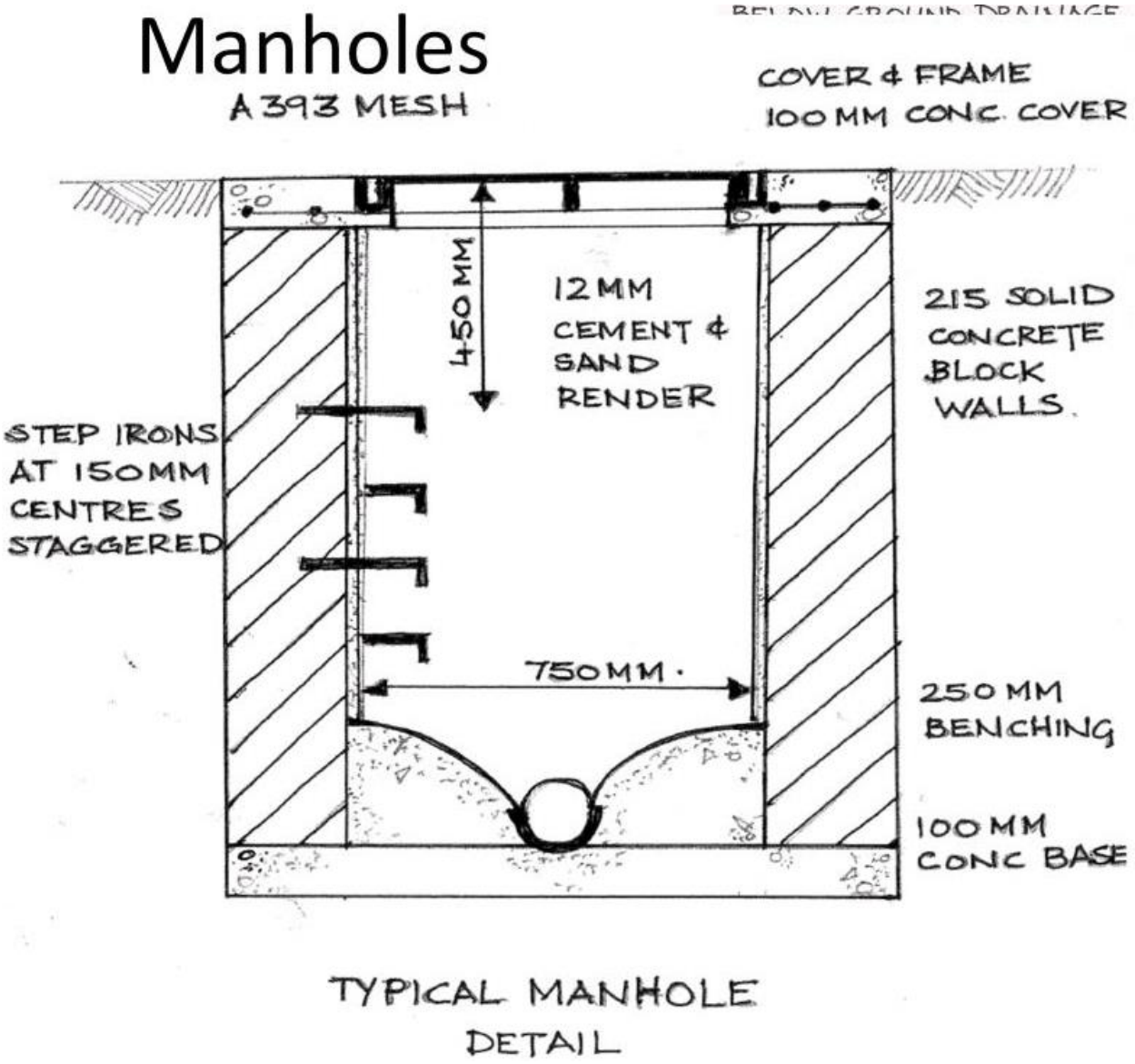

DRAWING 1

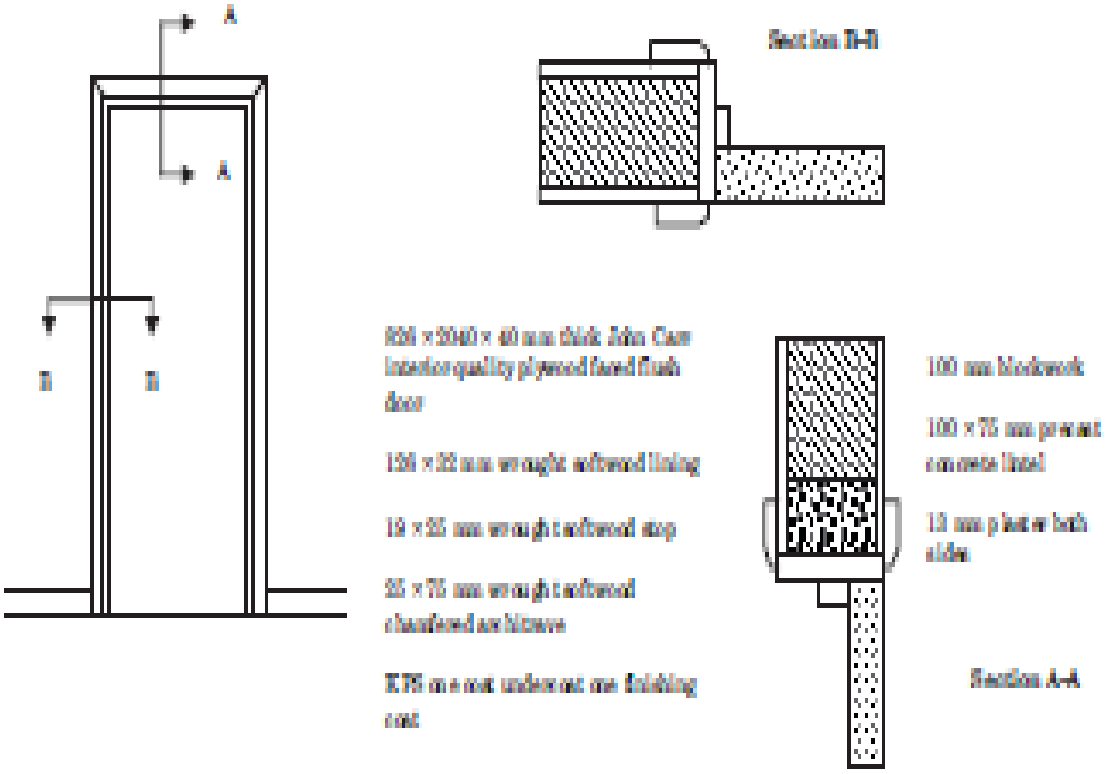
A
A
B
B
Section B-B
826 × 2040 × 40 mm thick John Cane interior quality plywood faced flush door
136 × 32 mm wrought softwood lining
19 × 25 mm wrought softwood stop
25 × 75 mm wrought softwood chamfered arrisses
1:3:6 cement mortar undercoat one finishing coat
100 mm blockwork
100 × 75 mm precast concrete lintel
13 mm plaster both sides
Section A-A

DRAWING NO 2

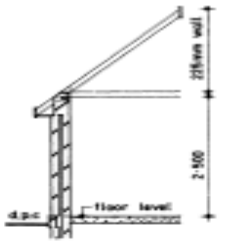

SECTION A–A

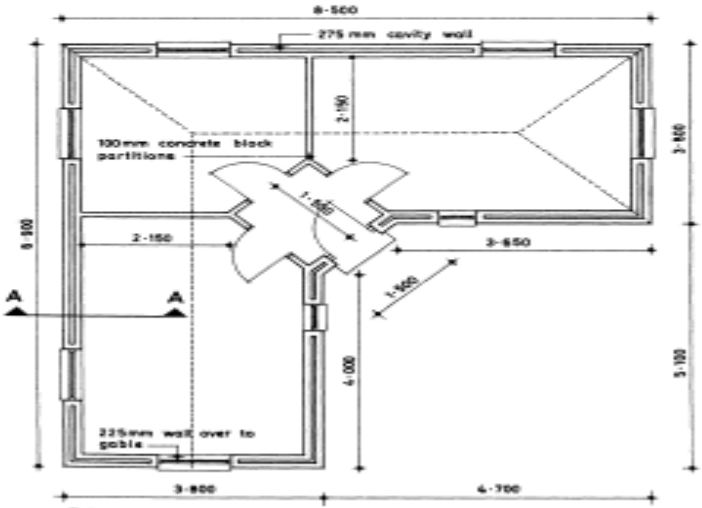

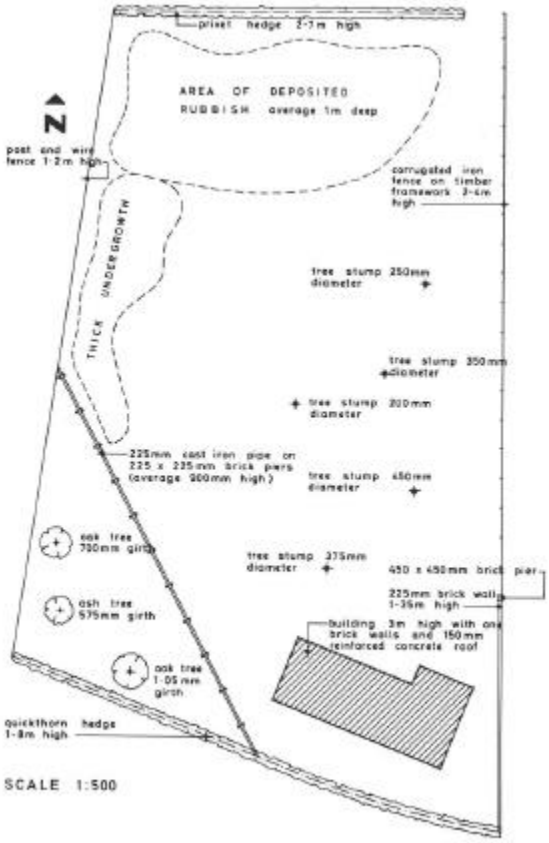

PLAN scale 1:100

DRAWING 3

privet hedge 2·7m high
AREA OF DEPOSITED
RUBBISH average 1m deep
N
post and wire
fence 1·2m high
corrugated iron
fence on timber
framework 2·4m
high
THICK UNDERGROWTH
tree stump 250mm
diameter
tree stump 350mm
diameter
tree stump 200mm
diameter
225mm cast iron pipe on
225 x 225mm brick piers
(average 900mm high)
tree stump 450mm
diameter
oak tree
700mm girth
tree stump 275mm
diameter
450 x 450mm brick pier
225mm brick wall
1·35m high
ash tree
575mm girth
building 3m high with one
brick walls and 150mm
reinforced concrete roof
oak tree
1·05 mm
girth
quickthorn hedge
1·8m high
SCALE 1:500

DRAWING 4