TECHNICAL UNIVERSITY OF MOMBASA

FACULTY OF ENGINEERING AND TECHNOLOGY

DEPARTMENT OF BUILDING & CIVIL ENGINEERING

UNIVERSITY EXAMINATION FOR:

DIPLOMA

EBC 2305 : MEASUREMENT OF BUILDING WORKS

END OF SEMESTER EXAMINATION

SERIES: APRIL 2016

TIME: 2 HOURS

DATE: Pick Date Apr 2016

Instructions to Candidates

You should have the following for this examination

-Answer Booklet, examination pass and student ID

This paper consists of **FIVE** questions. Attempt any THREE questions.

Do not write on the question paper.

Question ONE

Take off all quantities for the panel door shown in drawing no 01 including adjustments. **(20marks)**

Question TWO

Take off all quantities for the pitched roof shown in drawing no 02 including all rainwater goods. **(20marks)**

Question THREE

Take off all quantities for the substructure works shown in drawing no 03 including. **(20marks)**

Question FOUR

a) Briefly describe the following types of contracts.
   i) Lump sum contracts
   ii)Cost plus fixed fee contracts
   iii) Cost plus variable fee contracts
   iv) Package deal contracts **(12marks)**

b) Describe the following process of bill preparation
   i) Taking off
   ii) Squaring
   iii) Abstracting
   iv) Billing **(8marks)**

Question FIVE

a) Give two examples of provisional sums and two examples of prime cost sums showing how they are entered in a dimension paper. **(8marks)**
b) Explain negotiated contract as a method of procurement of a tender. **(4marks)**
c) Describe the following contract documents

i) Specifications
ii) Tender form
iii) Contract drawings **(8marks)**

12 Nº: PANEL DOORS

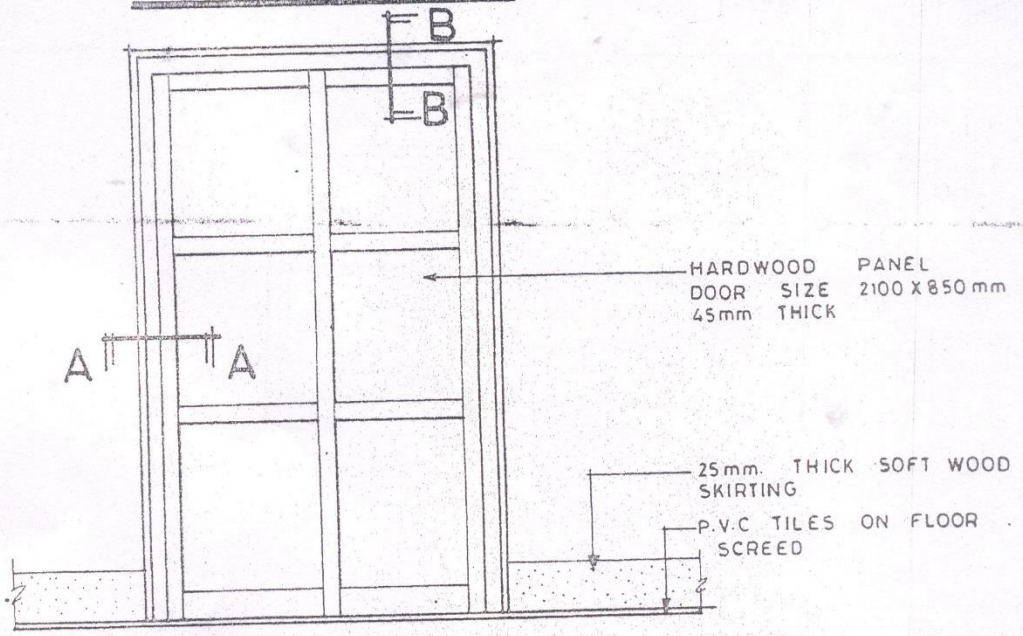

Internal elevation (n.t.s)

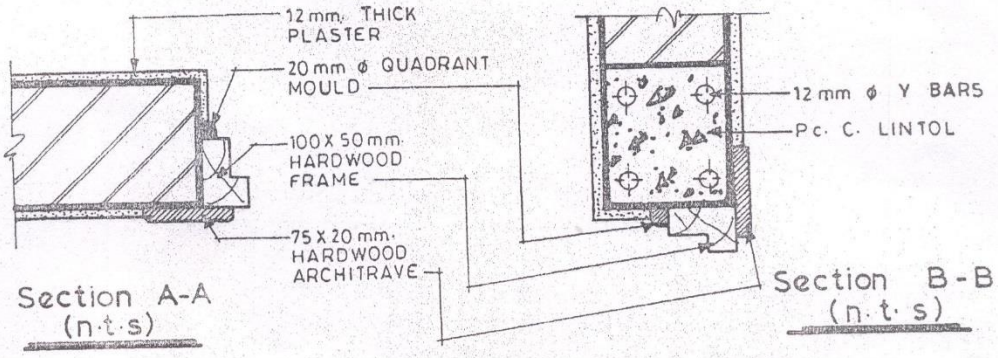

Section A-A
(n.t.s)

Section B-B
(n.t.s)

IRONMONGERY

- Union mortice lock
- Brass hinges 100 mm. long
- Brass coat hanger
- 25mm high rubber door stop
- Automatic door closer

DRG NO 02

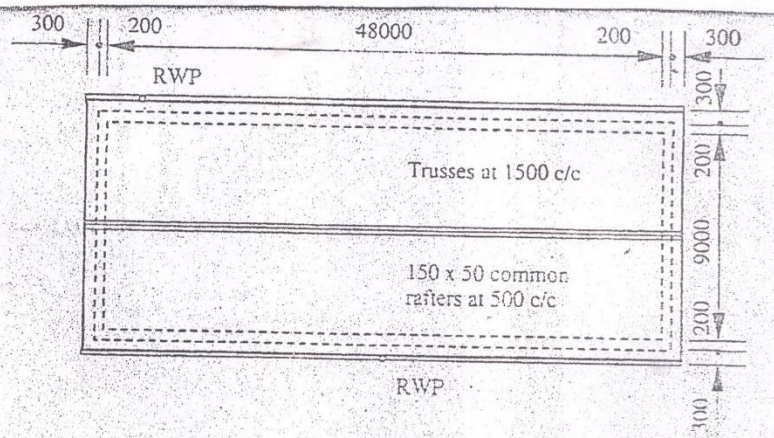

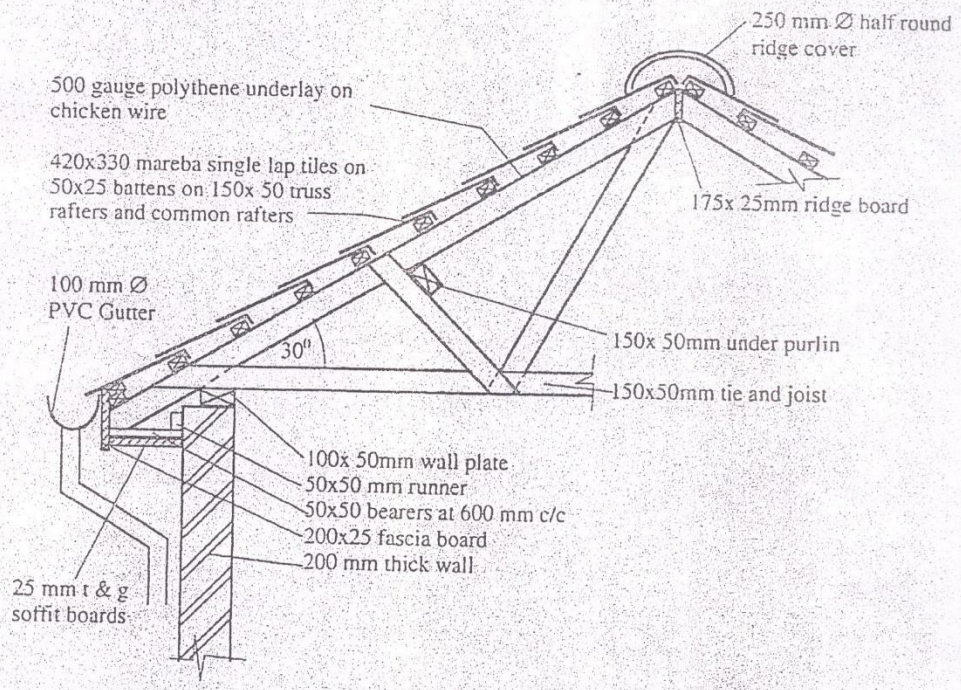

SECTION SHOWING ROOF DETAILS
DRAWING N°. 02

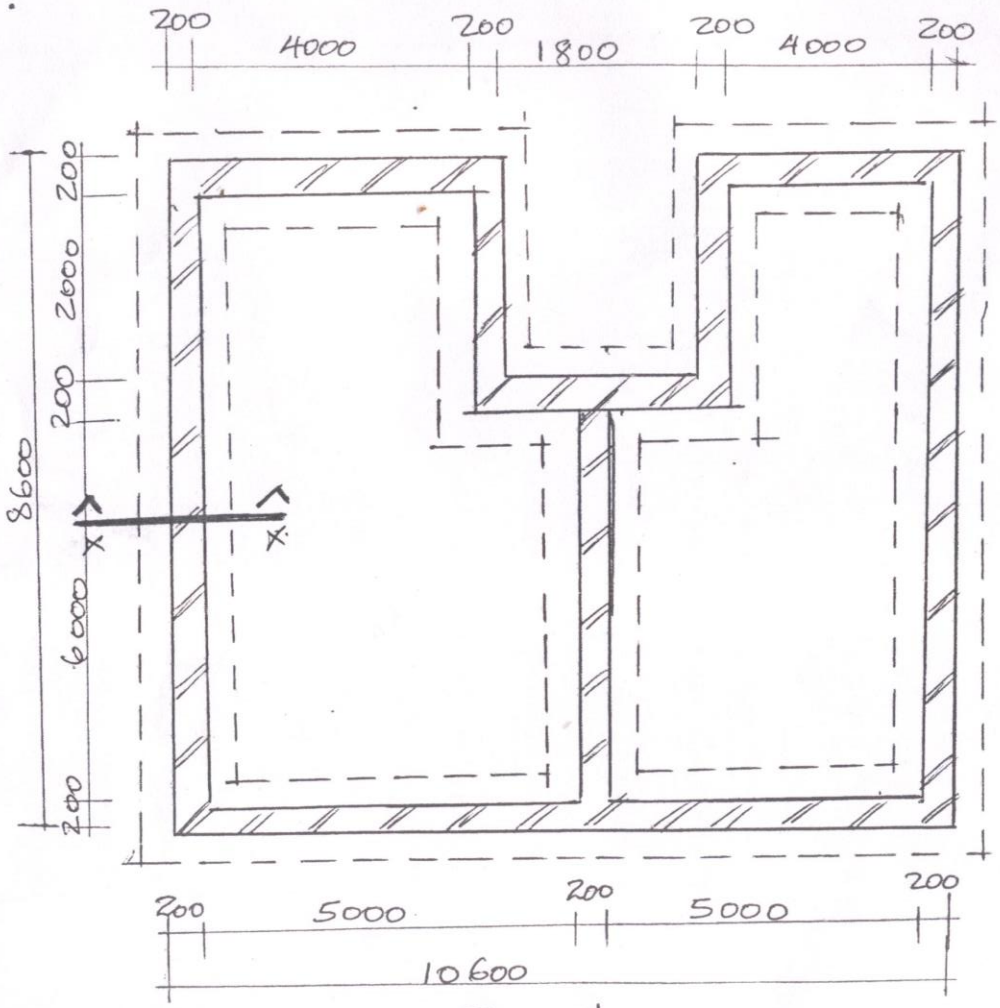

PLAN.

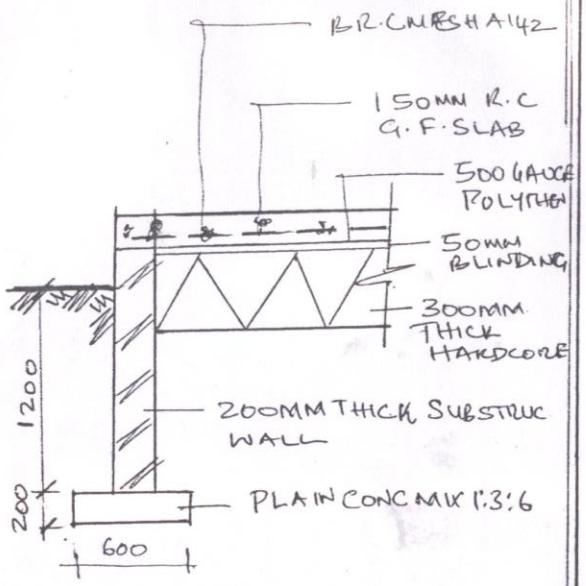

SECTION X—X

DRG NO 03

PROPOSED BUILDING WORKS