TECHNICAL UNIVERSITY OF MOMBASA

FACULTY OF ENGINEERING AND TECHNOLOGY

DEPARTMENT OF BUILDING AND CIVIL ENGINEERING

DIPLOMA IN CIVIL ENGINEERING

EBC 2305: MEASUREMENT OF BUILDING WORKS

END OF SEMESTER EXAMINATION

SERIES –APRIL 2016

TIME: 2 HOURS

INSTRUCTIONS TO CANDIDATES

You should have the following for this examination

- Answer booklet
- Pocket calculator
- Standard method of measurement for building works

This paper consists of **FIVE** questions

Answer any **THREE** questions

Maximum marks for each part of a question are as shown

QUESTION ONE

Take off all quantities for the substructures works shown in drawing no 01. **(20marks)**

QUESTION TWO

Take off all quantities for the flush door shown in drawing no 02 including adjustments **(20marks)**

QUESTION THREE

Take off all quantities for the flat roof shown in drawing no 03 including rain water goods. **(20marks)**

QUESTION FOUR

a) Outline FOUR uses of a bill of quantities **(6marks)**

b) Describe the following types of Bills of quantities

   i) Elemental
   ii) Traditional
   iii) Operational **(6marks)**

c) With suitable illustrations explain what is meant by running through dimension **(3marks)**

d) Describe the uses of a dimension paper **(5marks)**

QUESTION FIVE

i) Outline the term "variations" **(2marks)**
ii) Outline any 'four" processes of valuing variations **(6marks)**
iii) Describe any FOUR contact documents used in building contracts. **(12marks)**

FLAT CONCRETE ROOF

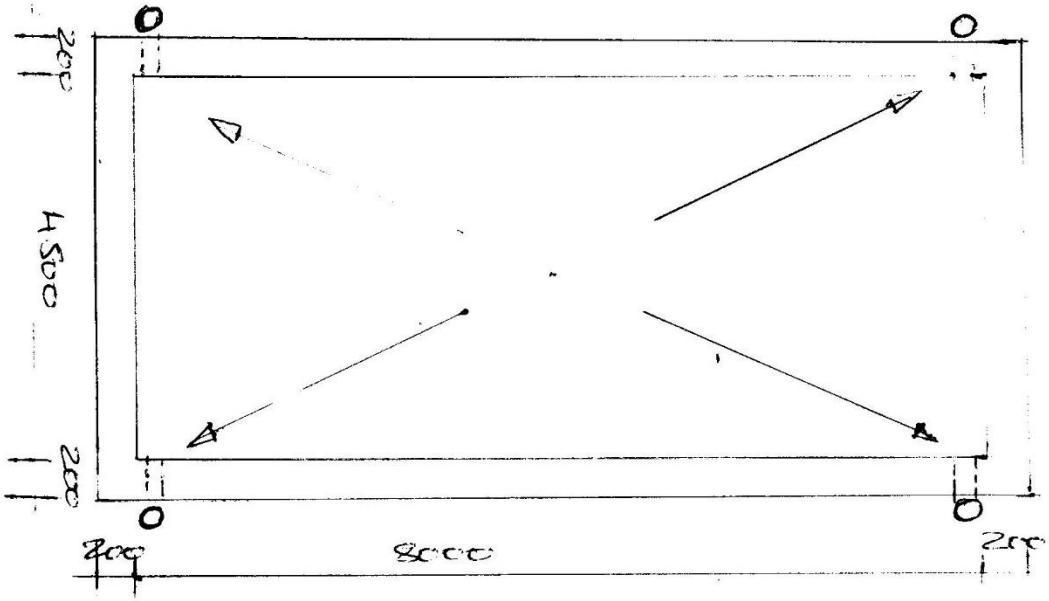

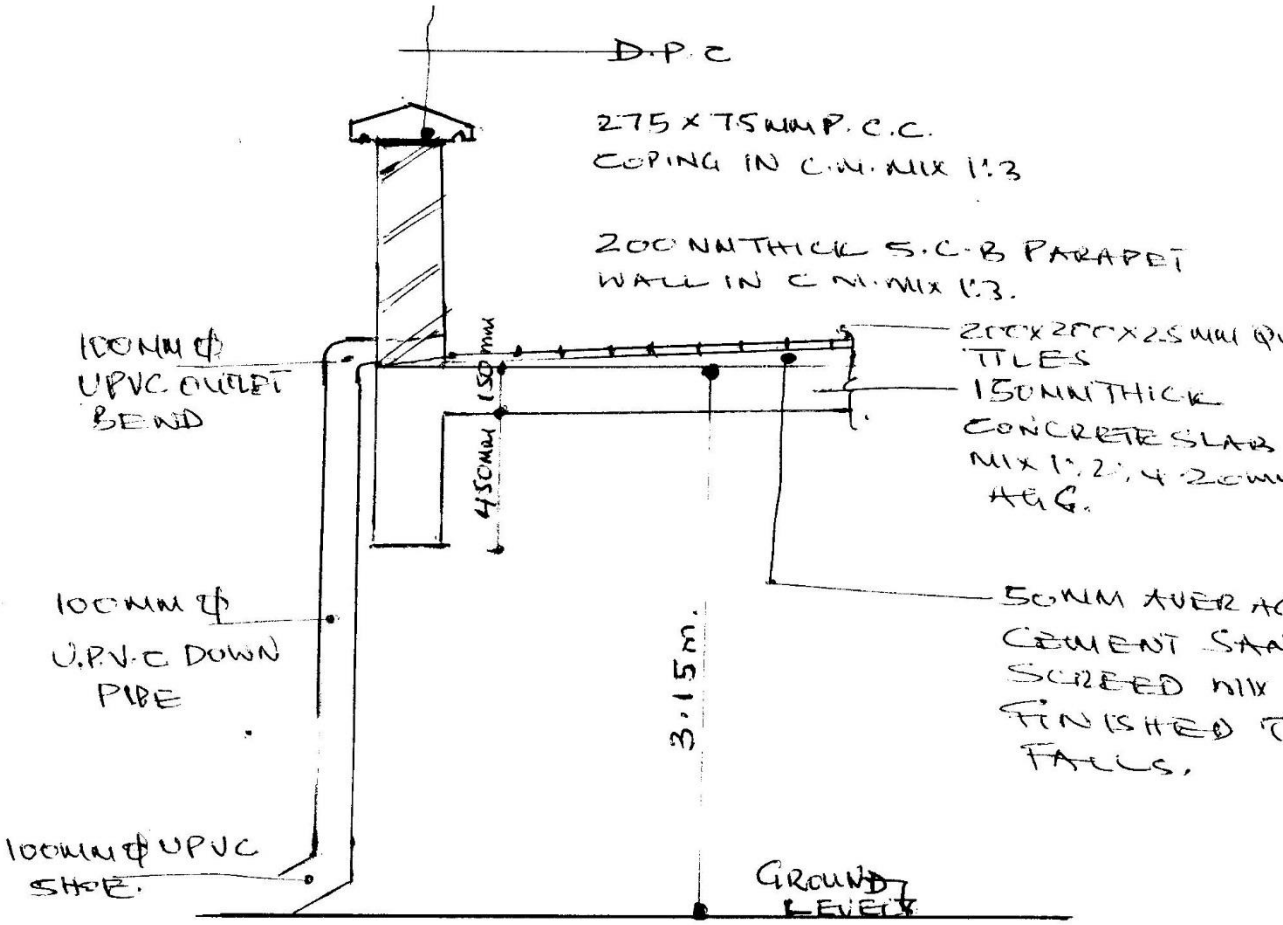

FLUSH DOOR [INTERNAL]

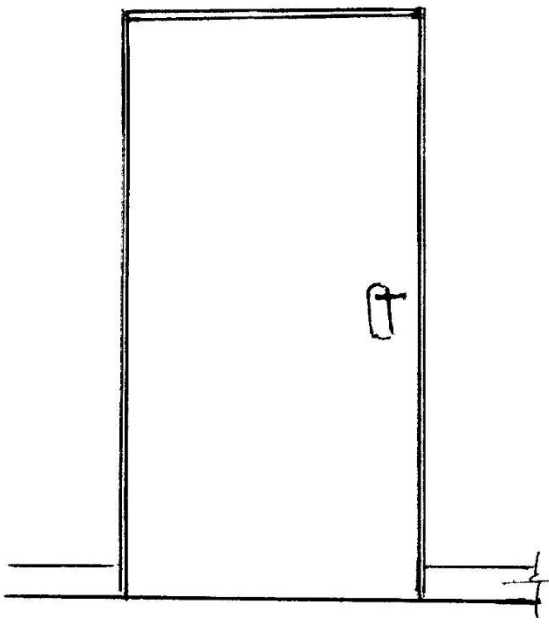

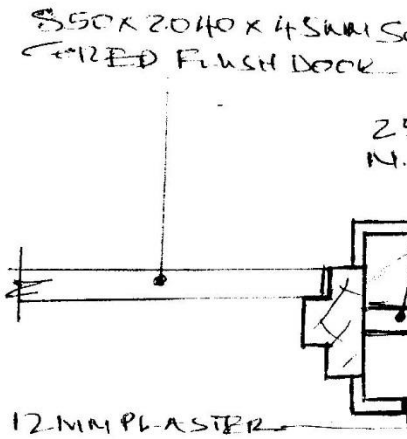

SECTION

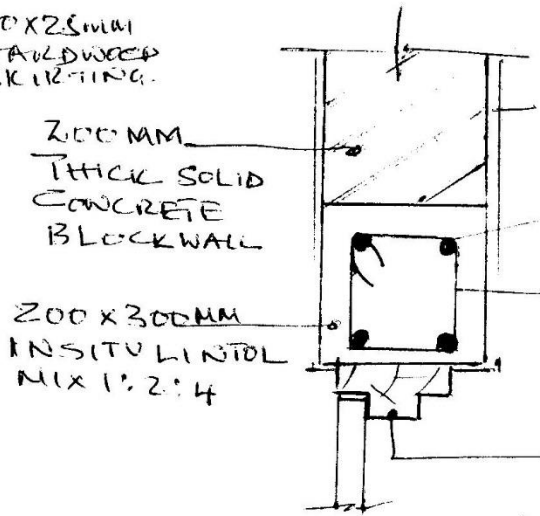

SECTION A

NOTES

1. IRONMONGERY: Supply and Fix the following Ironmongery items

1. 100mm wide brass butt hinges.
2. 3 lever mortice lock
3. 38mm rubber door stop
4. Automatic door closer type A198.
5. 150mm long brass barrel bolt

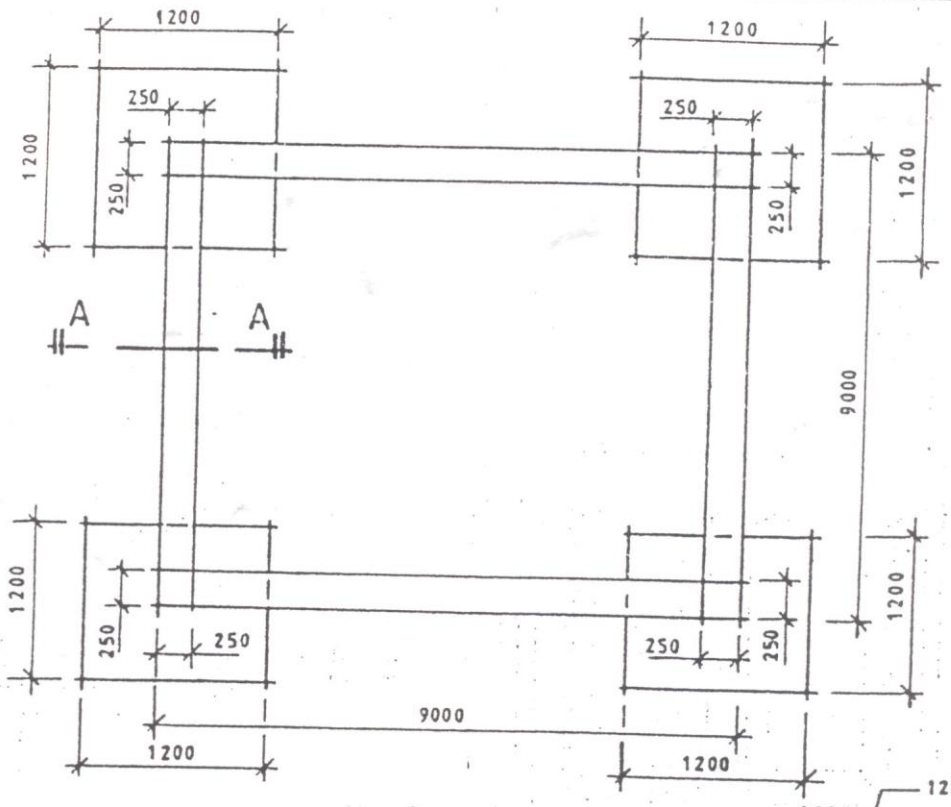

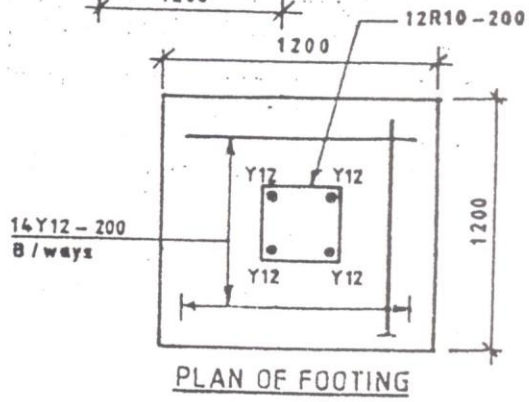

PLAN OF FOOTING

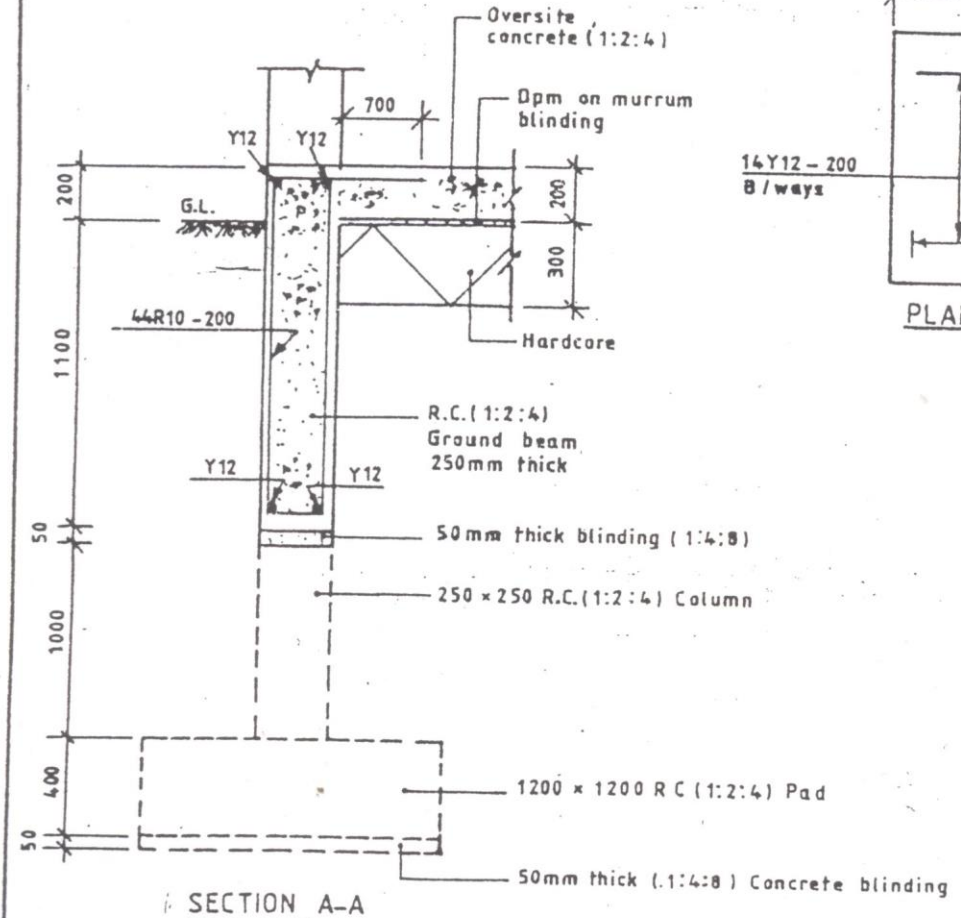

SECTION A-A

NOTE

1. Site is to be cleared.
2. Vegetable soil 300mm depth

DRG. No. 04